
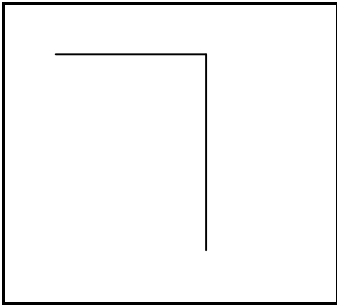


点図形

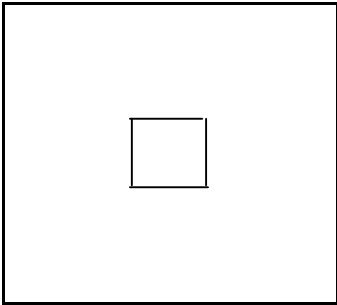
問題

点を繋いで、左のお手本と同じものを右の四角に書きましょう。


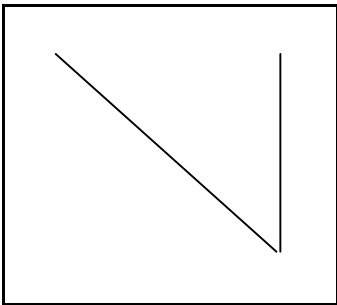
初級なので、回答方法として左手で点を追いかけて、右手で線をなぞって描いてゆきます。線は、縦横がまっすぐとなることが理想ですが初級は、とにかく書くことを心掛けます。




1




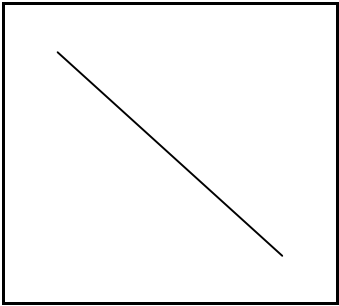
2




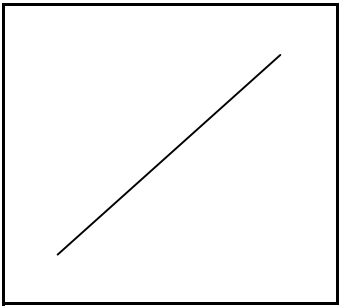
3



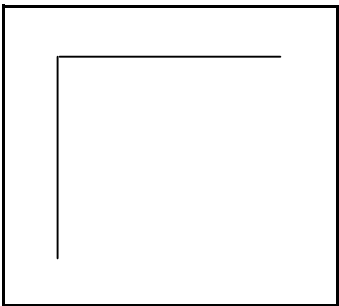
4





5




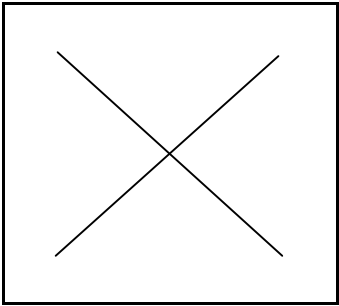
6



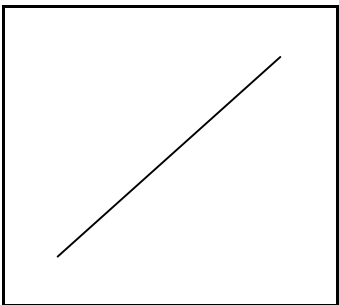
7




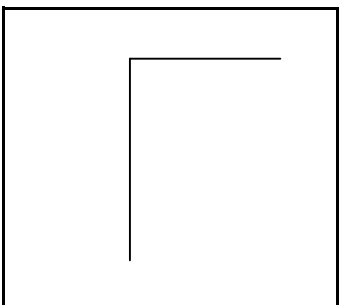
8



9



10



11

